WHAT TIME IS IT?

Name: _____ Class: _____

Draw hands on the clock according to the time. Number 1 is an example.

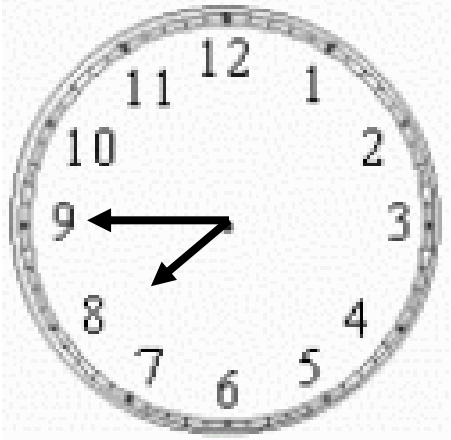 1. **a quarter to eight**	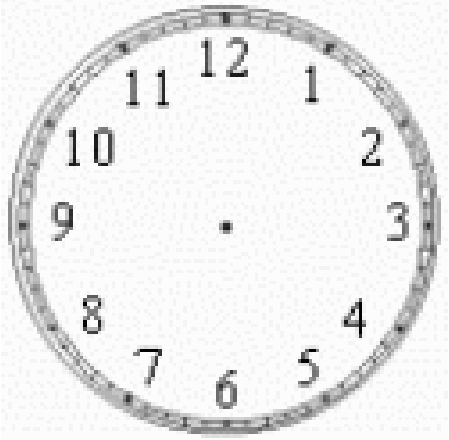 2. **half past nine**
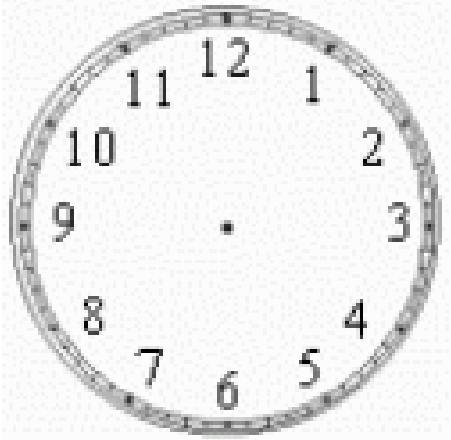 3. **a quarter past one**	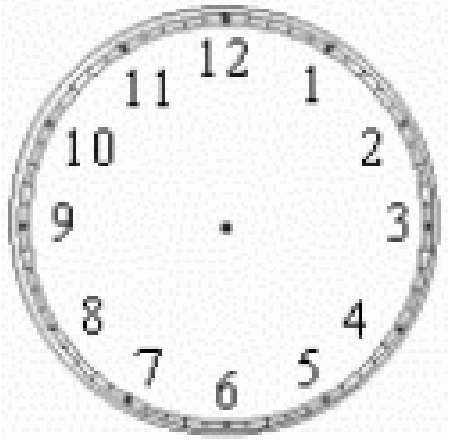 4. **twelve thirty five**
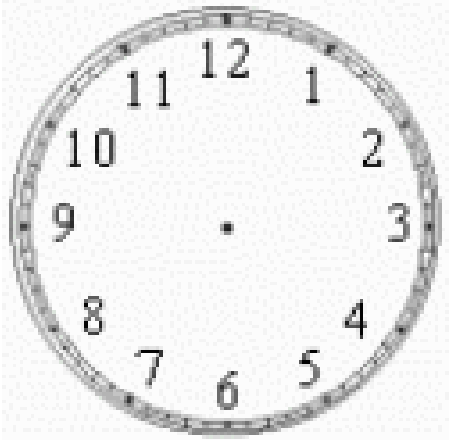 5. **five past ten**	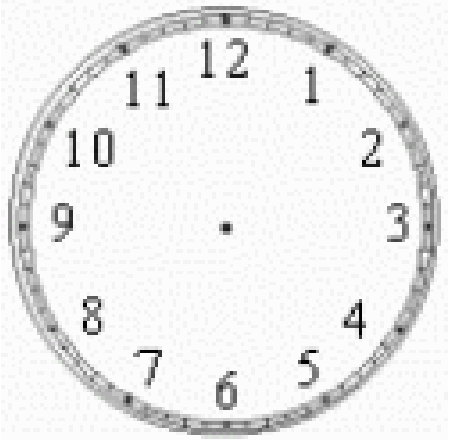 6. **ten to four**